DĚTSKÉ STRÁNKY

POČÍTÁME PUNTÍKY

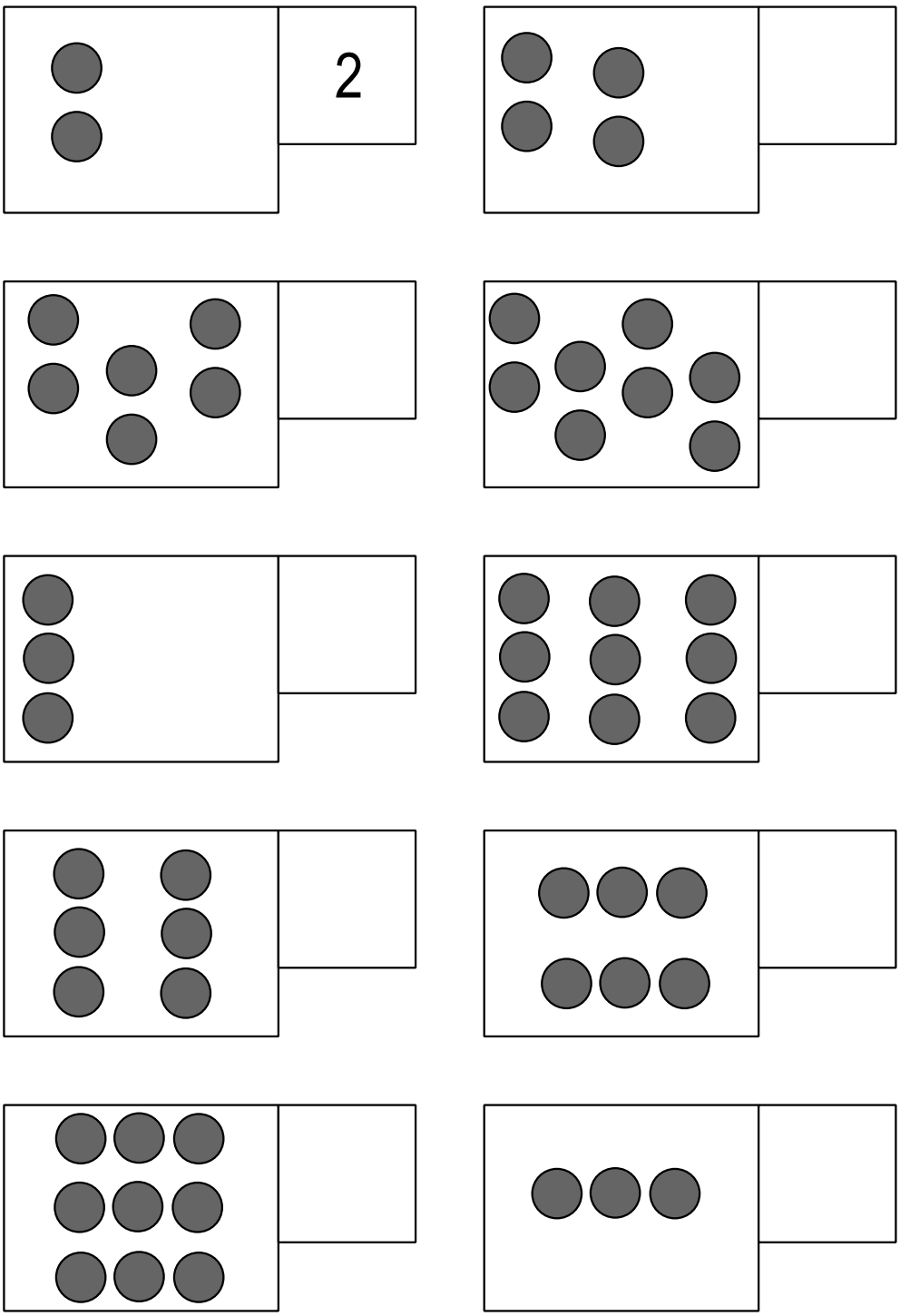

Spočítej puntíky a zapiš do rámečku správnou číslici.

Po kolika puntíkách jsi počítal(a)? Po jednom? Nebo to jde i jinak?

www.detskestranky.cz © imprimis